Delhi International School, Rohini

HOLIDAYS HOMEWORK (2018 -2019)

CLASS - III

Dear parent,

Each task is carefully planned in order to make it student friendly and interesting. All the tasks are related to the topics covered in April/May in classroom by the students. This is an effort to reinforce the concepts and make learning an enjoyable experience. In case you need any clarification regarding the homework you may call at the school reception from

8:00 AM to 2:30 PM on all working days.

<u>INSTRUCTIONS:</u>

1. **Submit all the holiday homework on the first day after summer vacation.**
2. **Revise the syllabus for the cycle test I to be held in July.**
3. **Follow the instructions carefully which is written before every subject.**

Delhi International School, Rohini

ENGLISH

CLASS III

HOLIADAYS HOMEWORK WORKSHEET

2018-2019

Q1. Read the story below and answer the questions.

One day, a poor woodcutter goes to cut wood near a river. While cutting wood, his axe slips from his hand and falls into the river. On losing his axe, the woodcutter begins to cry. On hearing his cry, a fairy appears before him with a golden axe.

"Is this axe yours?" she asks.

"This is not mine," replies the woodcutter.

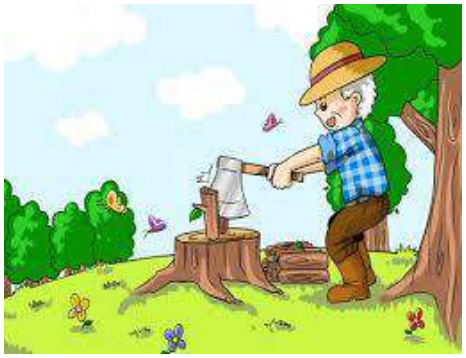

The fairy then dives into the water and appears with a silver axe.

"Is this axe yours?" she asks,

"This is not mine," replies the woodcutter.

The fairy again dives into the water and this time she appears with an iron axe. The woodcutter becomes very happy to see the axe and tells the fairy that the axe is his.

The fairy becomes very pleased with the woodcutter for his honesty and gives him the golden axe and silver axe as gifts along with his iron axe.

I. Answer the following.

a) What happens one day when the woodcutter goes to cut wood near a river?

_____

_____

b) Who appears before the woodcutter?

_____

_____

c) What does the fairy show the woodcutter the first time?

_____

_____

d) What does the fairy bring from the water the second time?

_____

_____

e) Why was the woodcutter happy?

_____

_____

II. Write (T) for true or (F) for false.

a) **The woodcutter took the golden axe.** _____

b) **He also took the silver axe.** _____

c) **The fairy was pleased with the woodcutter's honesty.** _____

Q2. Match the proper nouns with the common nouns.

Proper noun	**Common noun**
a) Mumbai	i) festival
b) Hindi	ii) holybook
c) The Ganga	iii) brand
d) Kanchenjunga	iv) storybook
e) Philips	v) river
f) Arabian Nights	vi) month
g) The Bible	vii) mountain
h) January	viii) language
i) Diwali	ix) city

Q3. Choose the correct collective nouns from the box and fill in the blanks.

Gang	**army**	**swarm**	**flock**	**herd**
band	**pride**	**grove**	**range**	

a) a_____ of lions.

b) a_____ of bees.

c) a_____ of robbers.

d) an_____ of soldiers.

e) a_____ of cows.

f) a_____ of sheep.

g) a_____ of trees.

h) a_____ of musicians.

i) a_____ of mountains.

Q5.

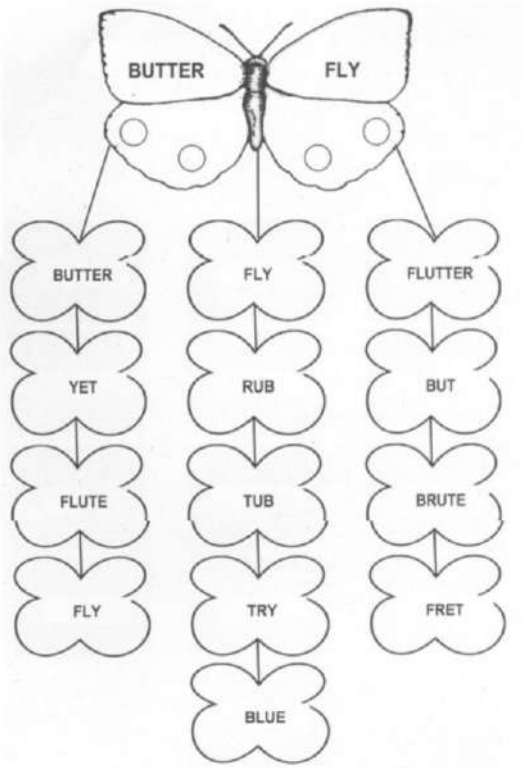

Lets have "Fun with Words. Make as many 3, 4 or 5 letter words as you can from one word. Place these words neatly on a cutout and hang them under a beautiful colour and decorated cutout of the main word. Admire your creatively being transformed into an amazingly gorgeous mobile for your class. Chose any one word according to the first alphabet of your name from the list given below. (An example is illustrated for you)

- Alphabet A-G (CROCODILE, SUNFLOWER, TORTOISE)
- Alphabet H-O (HIPPOPOPAMUS, PINEAPPLE, WATERMELON)
- Alphabet P-Z (CHOCOLATE, BLACKBERRY, SNOWWHITE)

Q6. Revise the syllabus done in the class.

ENJOY YOUR HOLIDAYS....!!!!!!

दिल्ली इंटरनेशनल स्कूल

हिन्दी ग्रीष्मावकाश कार्य

2018-2019

कक्षा – तीसरी **नाम- _____**

गृहकार्य के लिए निर्देश:

- सभी कार्य स्वच्छतापूर्वक एवं सुंदर लेख में करें।
- परियोजना कार्य A4 शीट पर करना है ।
- दिए गए अभ्यास–पत्र ध्यान पूर्वक करने हैं ।

प्रश्न 1 आपका मनपसंद खेल कौन –सा है ? उस खेल के प्रसिद्ध खिलाड़ियों के चित्र एकत्र कर शीट पर चिपकाए। चित्र के नीचे उनके नाम भी लिखिए ।

(**संकेत –** पत्र–पत्रिकाओं की सहायता लीजिए)

प्रश्न 2

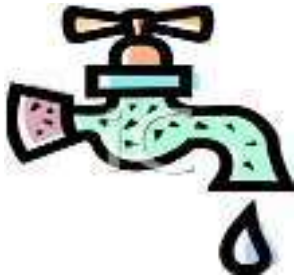

पाठ्यपुस्तक में से पाठ–6 पढ़िये तथा उसके आधार पर जल हमारे लिए कितना आवश्यक है, इसके महत्व तथा इसके संरक्षण के उपाय लिखिए।

_____

_____

_____

_____

अभ्यास-पत्र 1

प्रश्न 1

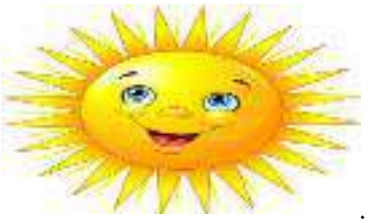

उचित शब्द लिखकर वाक्य पूरे कीजिए

1 सुबह का वातावरण कैसा होता है..... (सुहावना,नीरस)

2 हुआ सवेरा कविता में क्या त्यागने के लिए कहा है.....। (आलस ,बिस्तर)

3. काम्या के स्कूल मे क्या था .....। (बाल-दिवस ,खेल -दिवस)

4 तीसरी कक्षा की दौड़ कौन सी थी.....। (बोरी दौड़ ,मेढक दौड़).

5 रूपा को बात-बात पर क्या आता था.....। (गुस्सा , हँसी)

6 रूपा को उसकी माँ ने क्या दिखाया .....। (शीशा , थप्पड़)

प्रश्न 2 दिए गए शब्दों से वाक्य बनाइए—

1 फूलदान - .....

2 गुस्सा - .....

3. बस्ता – .....

4 पाठशाला – .....

5 झटपट – .....

6 भद्दा – .....

7 दमका – .....

8 अनुरूप – .....

प्रश्न 3 पर्यायवाची शब्द लिखिए

1 सवेरा –

2 आसमान –

3 स्कूल –

4 बच्चा –

5 आदत –

प्रश्न 4 विलोम शब्द लिखिए

1 अंधकार –

2 चतुर –

3 सुंदर –

4 नया –

5 वीर –

6 सरल –

7 धनवान –

8 फूल –

अभ्यास – पत्र 2

प्रश्न 1 रिक्त स्थान भरिए —

1 हिंदी वर्णमाला में कितने स्वर है.....।

2 दो वर्णों के मेल से बने व्यंजन को .....कहते है।

3 हिंदी वर्णमाला में कुल .....व्यंजन है।

4 ज्ञ वर्ण किन दो वर्णों के मेल से बना है .....।

5 क्ष वर्ण से तीन शब्द बनाइए .... ।

6 संज्ञा के स्थान पर आने वाले शब्दों को ..... कहते हैं।

प्रश्न 2 संज्ञा शब्द छाँटिए तथा संज्ञा का भेद बताइए—

1 रामायण की कथा प्रेरणादायक है।

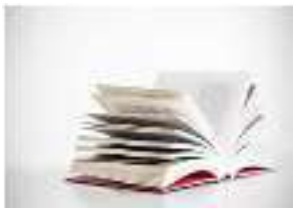

2 फल खाना सेहत के लिए उपयोगी होता है।

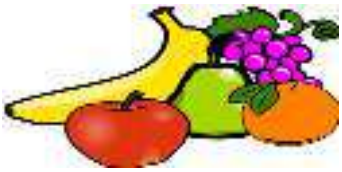

3 गीता बहुत करूणामयी है।

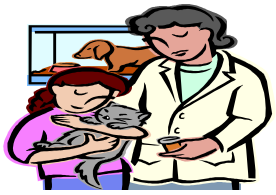

4 ऐनक लगानें से साफ नज़र आता है।

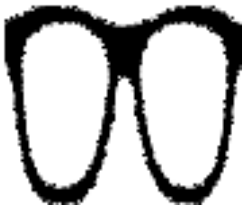

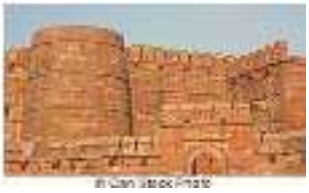

5 लालकिला दिल्ली में है ।

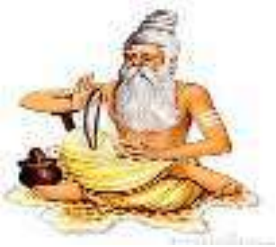

6 ऋषियों का आदर करना चाहिए।

प्रश्न3 सर्वनाम शब्द रेखांकित कीजिए —

1 यह मोहन का घर है।

2 इस घड़े में क्या है।

3 तुम दोनो कहाँ जा रहे हो?

4 हम सब भारतीय हैं।

5 मैं अपना काम स्वयं करती हूँ।

6 दुध में कुछ गिर गया है।

प्रश्न 4 नीचे दिए गए शब्दों के लिंग बदलों—

1 गायक – .....

2 सेविका – .....

4 धोबी – .....

5 मामा – .....

6 हाथी – .....

प्रश्न 5 नीचे दिए गए शब्दों को बहुवचन में बदले —

1 बेटी – .....

2 पंख – .....

3 सिक्का – .....

4 बच्चा – .....

5 गहना – .....

6 कुरसी – .....

7 माला – .....

8 गुड़िया – .....

Delhi International School, Sector-3,Rohini

Name: _____ **Class: III - ___** **Date: _____**

Subject: Mathematics **2018-2019** **Topic: Holiday Homework**

Q1)

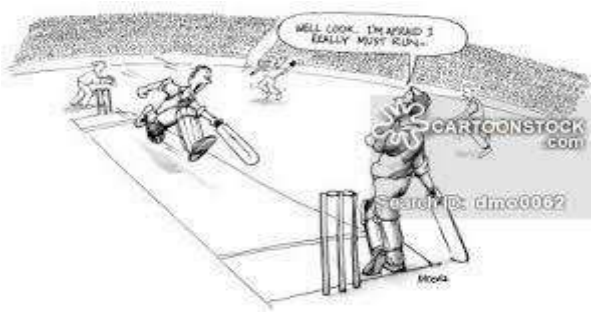

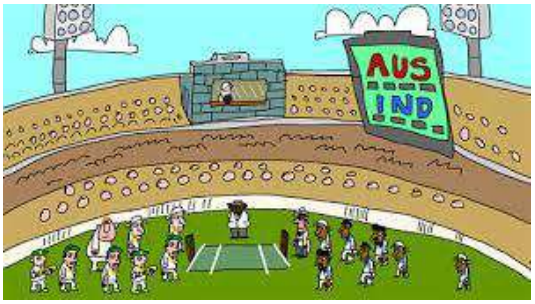

Given below are the top scores of the IPL 2011. Write the scores in word and also arrange them in ascending order:

1) Sachin Tendulkar	530 scores	4) Harbhajan Singh	351 scores
2) Virat Kohli	622 scores	5) Yuvraj Singh	455 scores
3) Virendra Sehwag	421 scores	6) Gautam Gambhir	392 scores

1) _____
2) _____
3) _____
4) _____
5) _____
6) _____

Ascending Order

_____, _____ , _____ , _____ , _____

Q2) Write the face and place value of 7 in the following

3517 8579 4780

NUMBER	FACE VALUE	PLACE VALUE
_____	_____	_____
_____	_____	_____
_____	_____	_____

Q3) Fill in the blanks

a) 5230 + 355 + 15 = 15+ _____ + 355.
b) The largest number formed by 2, 3, 5, 0 is _____.
c) Write the predecessor and successor: _____3360_____.
d) 27 in Roman Numeral is _____.
e) 3030= 3000+ _____ +_____ +_____

Q4)

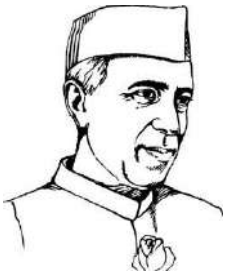

Answer the following

a) Identify the name of personality?

_____

b) What is his date of birth?

DAY	
I	IV

MONTH	
I	I

YEAR			
I	VIII	VIII	IX

Q5) Round off as mentioned in brackets.

a) 3081(nearest 1000) _____
b) 6155(nearest 100) _____
c) 793 (nearest 10) _____

Q6) Write each of the following in expanded form and add.

a) 1302 + 695

b) 3182 + 2809

TH	H	T	O	Expanded Form

TH	H	T	O	Expanded Form

Q7)

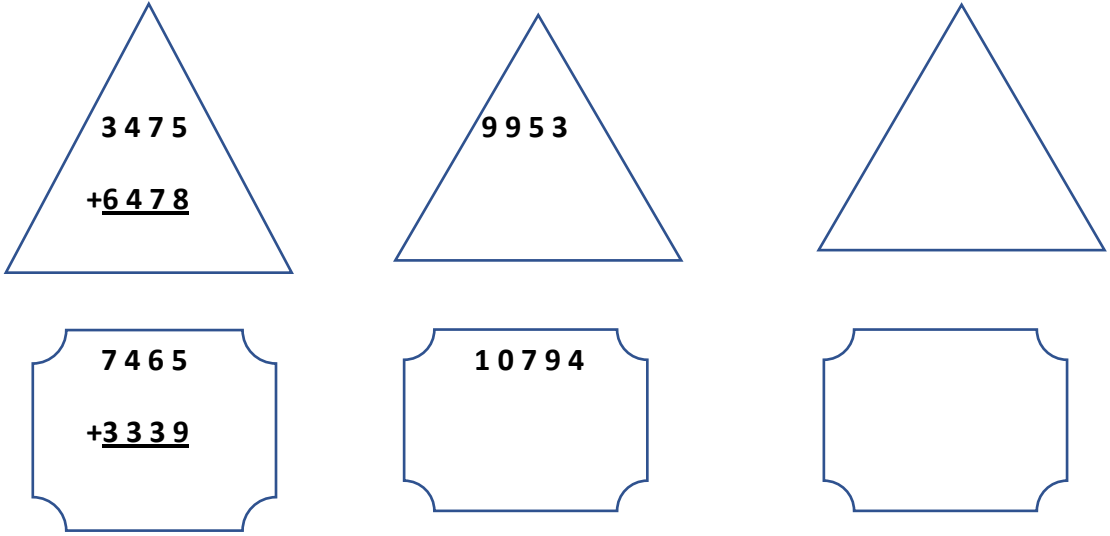

Solve for the sum on the addition sentences inside each shape. If it matches the answer on the shape beside it, colour the shape with the answer (you can use any colour). If not, then write the correct answer on the empty shape.

Q8) Solve these word problems.

a) Sonu is learning the sign language. He learned 324 signs in the first month and 150 signs in the second month. How many signs did Sonu learn in all?

Signs learned in first month = _____

Signs learned in second month = _____

Total number of signs learned = _____ + _____

ANS. Sonu learned _____ signs in all.

b) A dance class had 147 students at the beginning of the month. 159 more students joined by the end of the month. How many students are there in the dance class now?

Students in the beginning of the month = _____

Students joined more at the end of the month = _____

Total number of students in the dance class = _____ + _____

ANS. There are _____ students in the dance class.

Q9) 3 X 3 Magic square

Fill in the boxes with the numbers given in the bubbles so that every row, column and diagonal add up to the same amount.

TOTAL 21

10		**8**
	7	**9**
6	**11**	

4 5 3

TOTAL 18

9	**2**	
4	**6**	
	10	**3**

8 7 5

Q10) Collect some wrappers of articles like biscuits, wafers, etc.

Write their price in the table (format given below) and find the total amount invested for these items. (**Do activity on A-4 size sheet.)**

GROCERY ITEMS	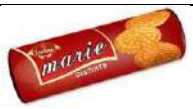 **Biscuit**	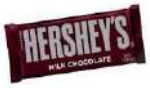 **Chocolate**				**TOTAL AMOUNT**
COST	₹_____	₹_____				₹_____

Delhi International School, Sector-3, Rohini

Name: _____ **Class: III-**

Subject: Science

Topic: Safety , Housing and Clothing

HOLIDAYS HOMEWORK WORKSHEET

2018-2019

I feel safe at home when...

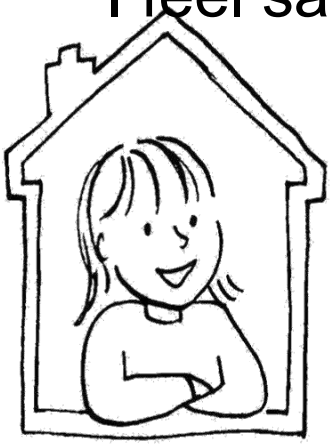

I feel safe at school when...

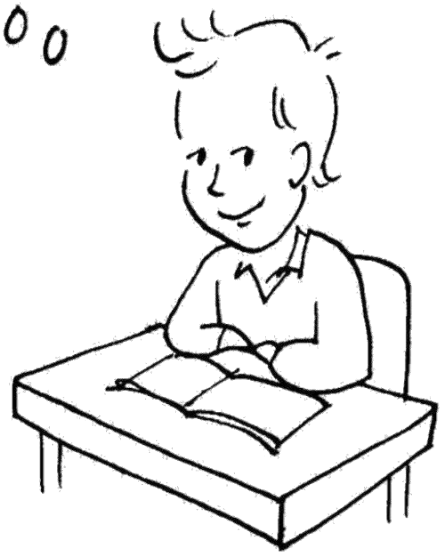

I. Name the following:

(i) The fibre that comes from sheep.

(ii) In summer we wear clothes made from these plants.

(iii) Silk fibre is made by this insect.

(iv) Example of plant fibre.

(v) Name one synthetic fibre.

II. Match the columns:

(i) Nylons	(a) animal skin
(ii) Soldier	(b) fibre not obtained from plants or animals
(iii) Doctor	(c) tough uniform
(iv) Leather	(d) white coat

III. Staple/Paste 4 by 4 piece of the following fabrics

A. Nylon B. Cotton C. Silk

D.Wool F. Jute G. Terrycot

H. Polyster I. Rayon J. Jeans

Delhi International School
Holidays Homework

Name: _____ **Class: _____** **Date:_____**

<u>Subject</u>: Social Studies **<u>Topic</u>: Taking care of our environment**

<u>2018-2019</u>

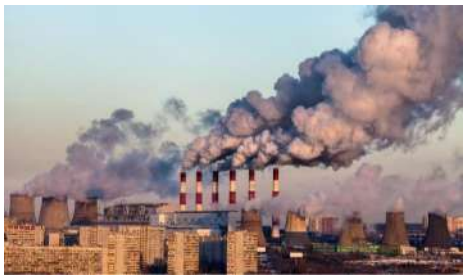

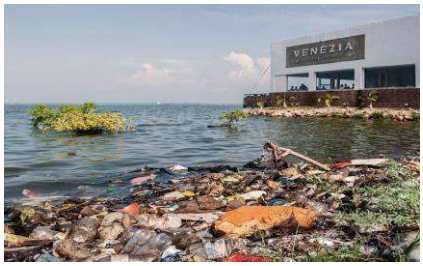

_____ _____

Types of Pollution

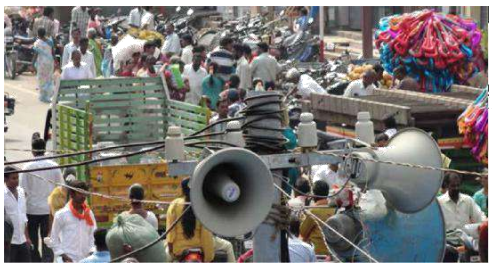

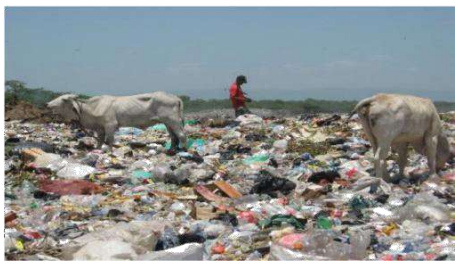

_____ _____

SOURCES OF AIR POLLUTION		SOURCES OF WATER POLLUTION
1.		
2.		
SOURCES OF NOISE POLLUTION		**SOURCES OF LAND POLLUTION**
1.		
2.		

WAYS TO REDUCE POLLUTION

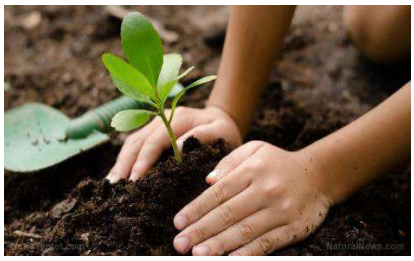

_____

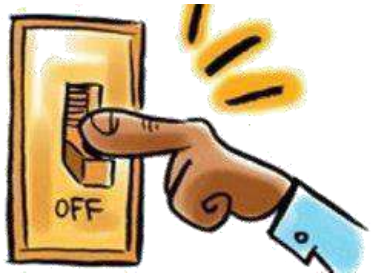

_____

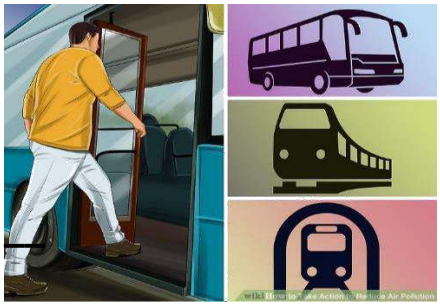

_____

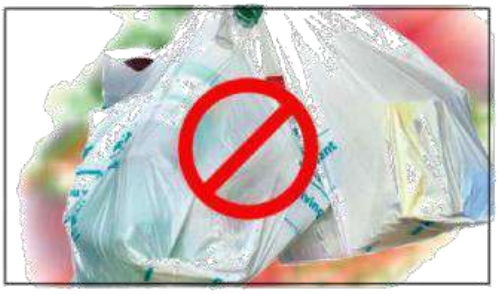

_____

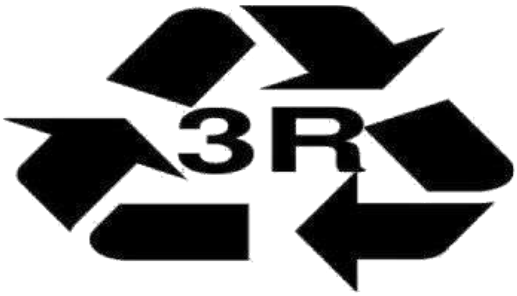

_____

Q. Research about any one famous festival of the following countries:

1. China
2. Japan
3. India
4. Spain

Prepare a beautiful chart including the following information:

1. Pictures related to festivals.
2. History or Tradition behind the festival.
3. How are they celebrated?
4. Significance of the festival.

Choose according to the first alphabet of your name. (An example is illustrated for you)

Alphabet A-F – China
Alphabet G-M -- Japan
Alphabet N-R -- India
Alphabet S-Z – Spain

Also the child needs to present it in the class.

Delhi International School, Rohini

CLASS III

HOLIDAYS HOMEWORK

COMPUTER

2018-2019

1.

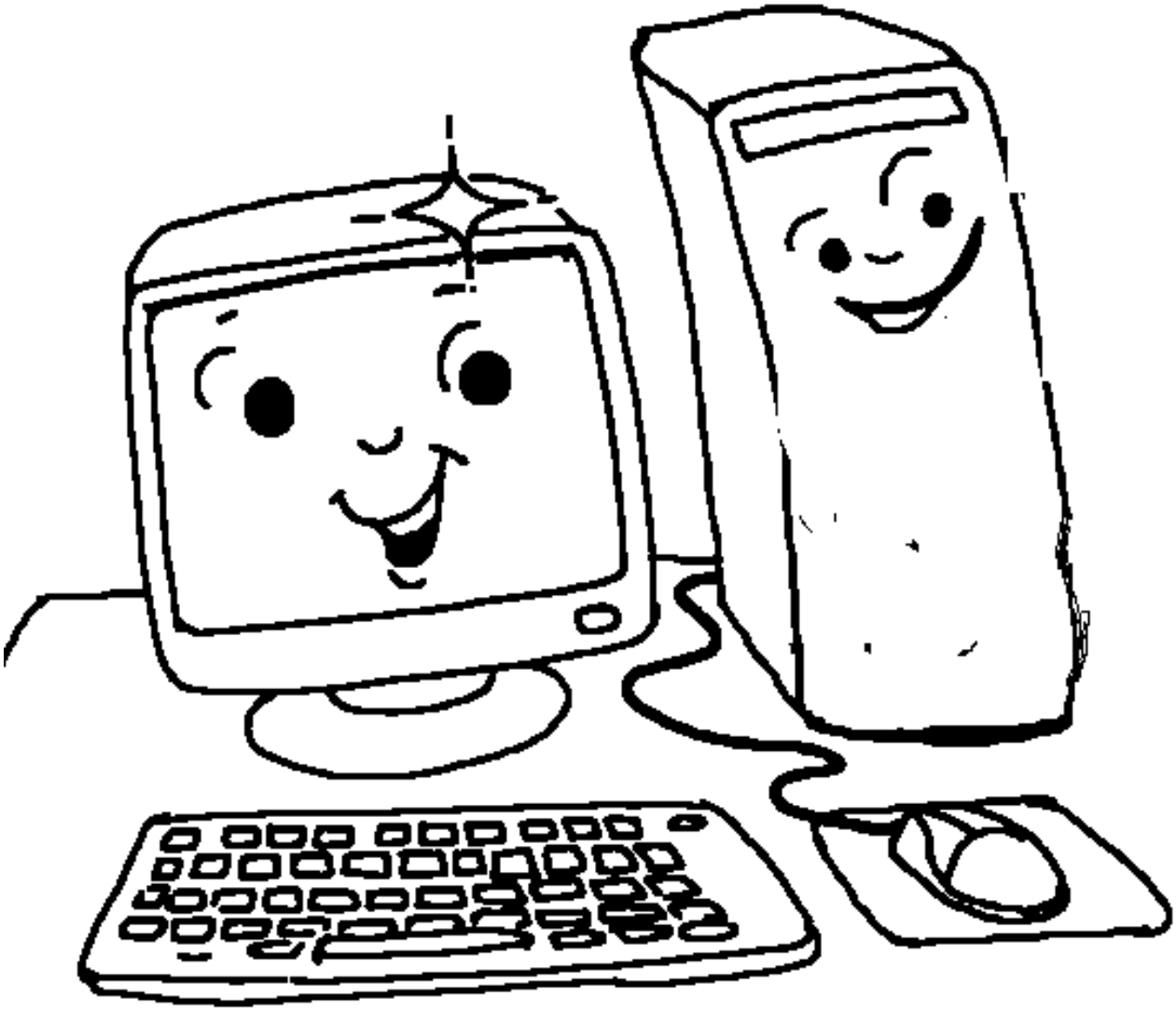

Color the parts of the computer
   Monitor in Yellow, CPU in Blue, Keyboard in Green and mouse in Red.

2. Identify the parts of the computer and circle it.

CPU	Key	Rat	PUC	Board
Keyboard	Mouse	Blackboard	Phone	Speaker
Cat	Printer	Cupboard	Cooker	Pen

3. Fill in the blanks :

a. _____ is the brain of the computer (Keyboard/ CPU).
b. _____ is like a television (Speakers/ Monitor).
c. _____ is a pointing device (Keyboard/ Mouse).
d. _____ works like pencil of the computers (Printer/ Keyboard).
e. We hear sound produced by the computer through _____(Printers/ Speakers).
f. _____ prints what you see on the monitor (Printer/ CPU).
g. _____ and _____ have power (on/ off) switch (Keyboard/ CPU/ Mouse/ Monitor).

4.

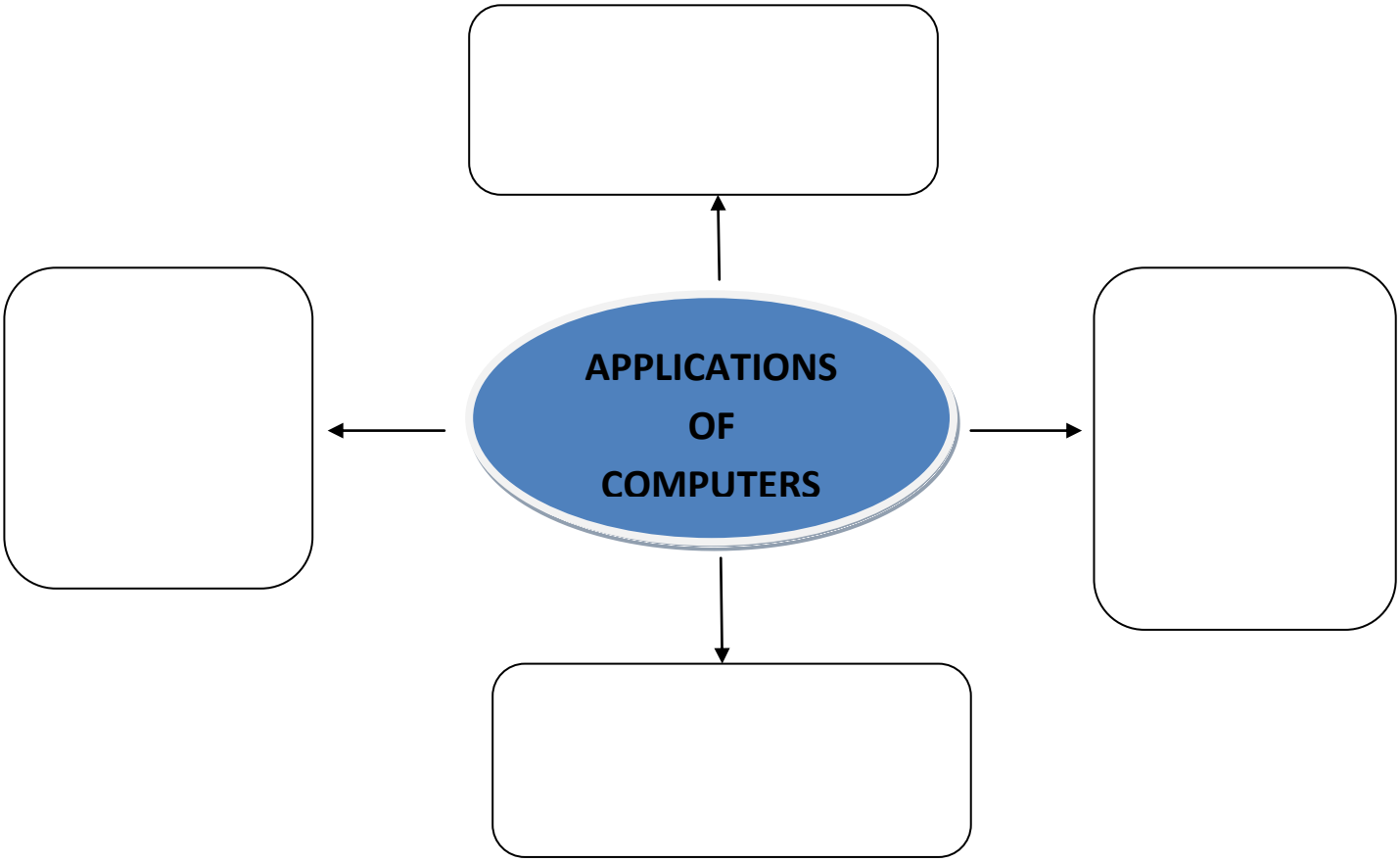

Write the applications of Computers.

Delhi International School, Rohini

CLASS III

2018-2019

ART AND CRAFT

HOLIDAY HOMEWORK

Complete the doodle pages as mentioned below:

Classes	Doodle Book
III	Pg-8,9,10,17,29